2D Shapes: Properties

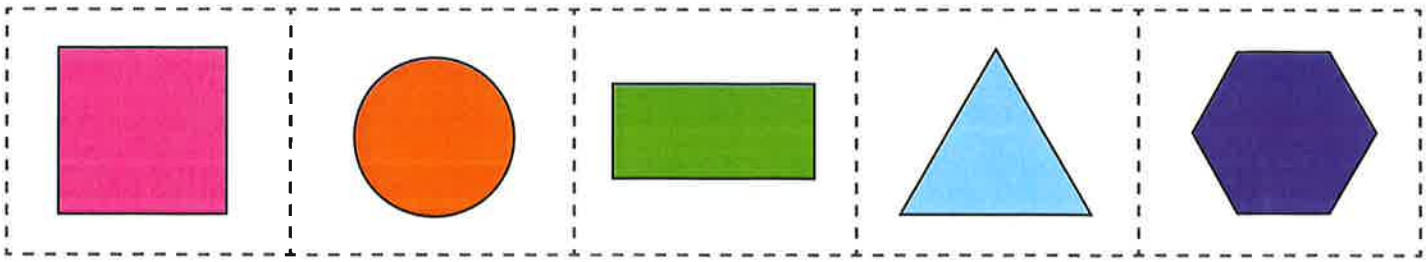

Cut out the shapes and match them to the correct description.

	6 straight sides 6 vertices This 2D shape is a _____
	3 straight sides 3 vertices This 2D shape is a _____
	No straight sides No vertices This 2D shape is a _____
	4 straight sides 4 vertices This 2D shape is a _____
	4 straight sides all the same length 4 vertices This 2D shape is a _____

twinkl

visit twinkl.com

2D Shapes: Sides

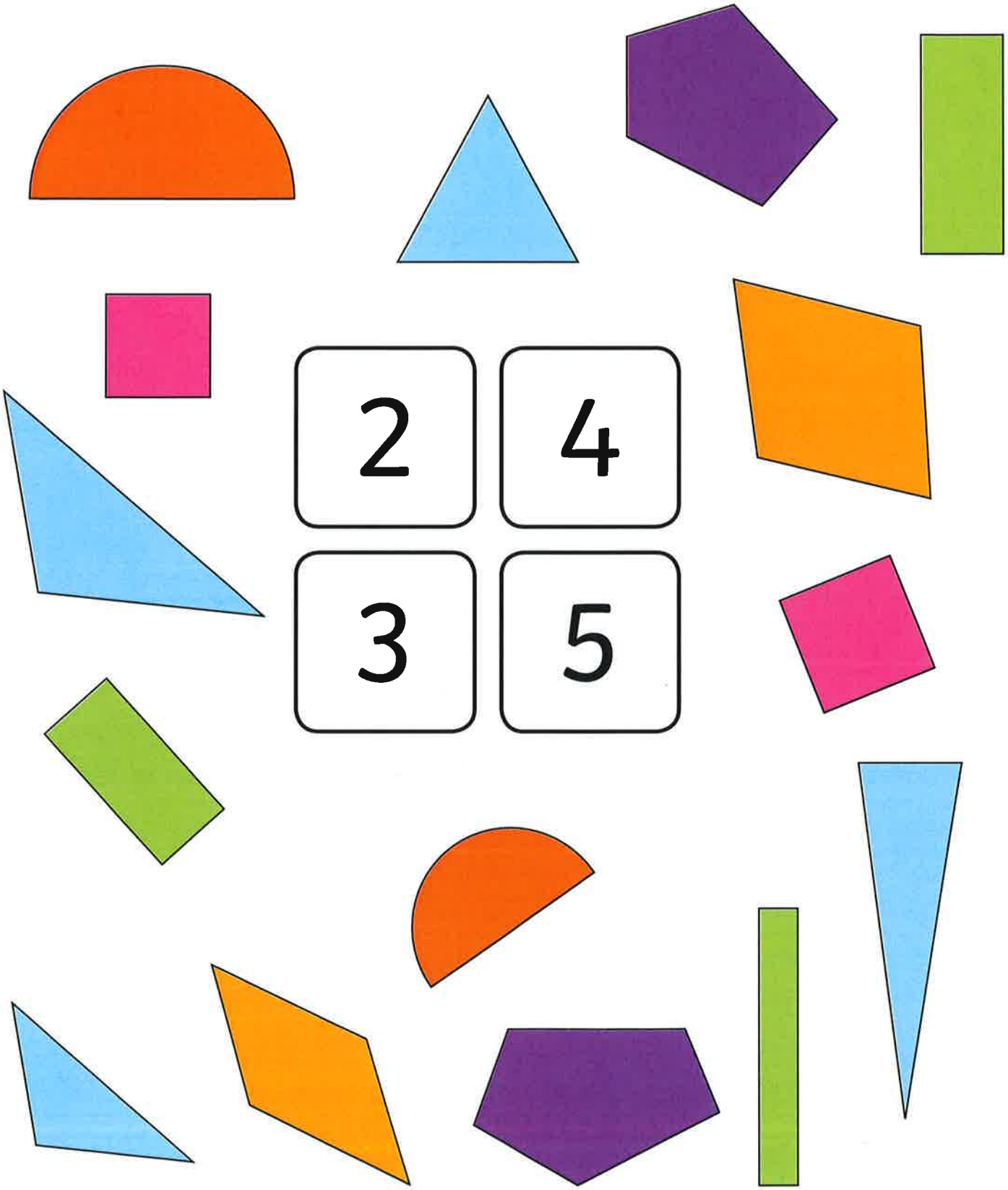

Count all the sides on the shape and then draw a line connecting it to the correct number.

Pizza Shape Colouring

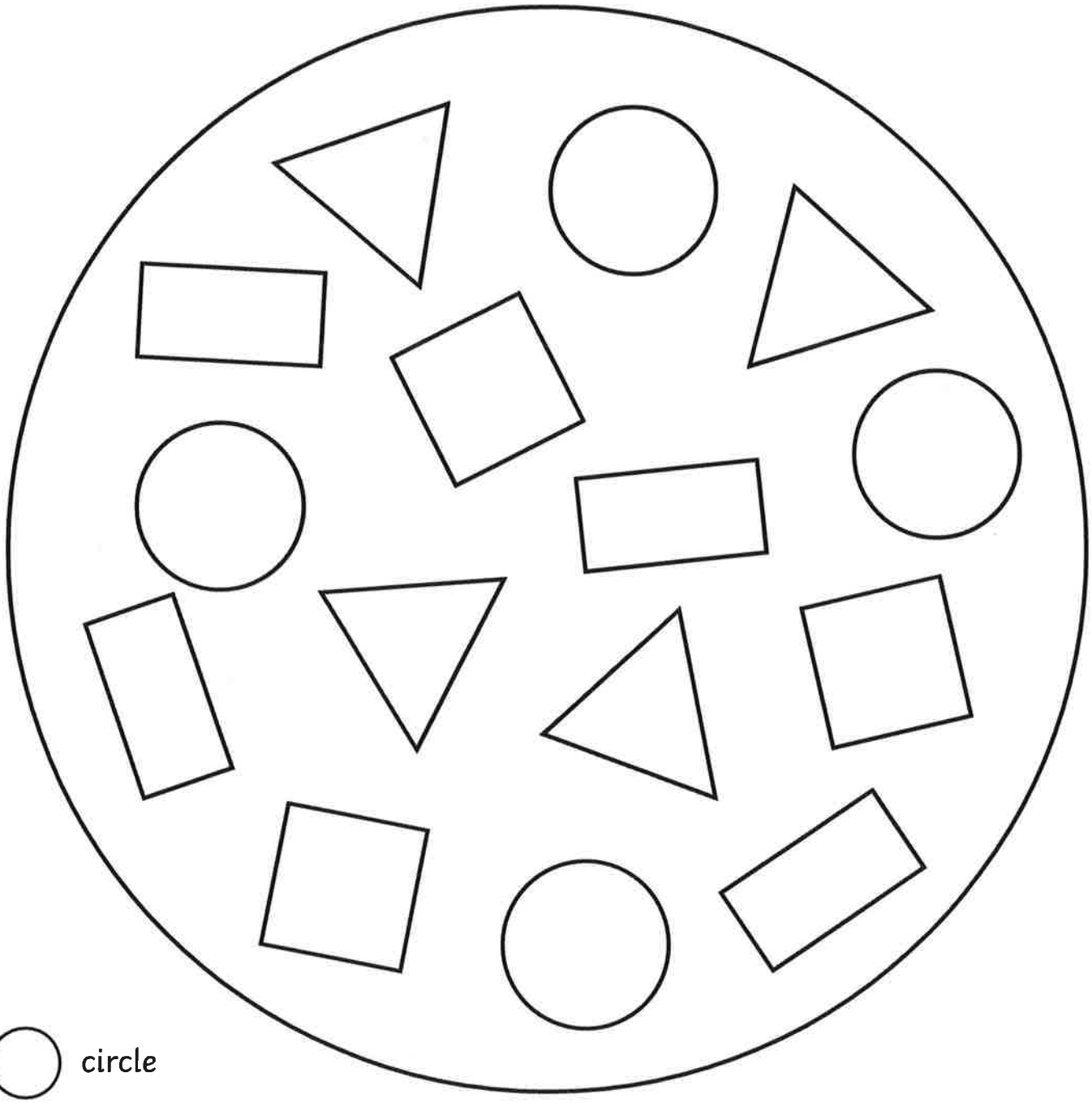

circle

square

triangle

rectangle