CI M.N

Minibeast Addition

Write the answers in the circles. Then write the number sentence on the line below.

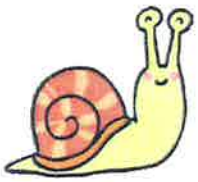 + 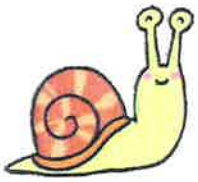 = ◯

_____

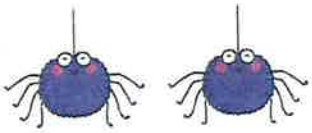 + 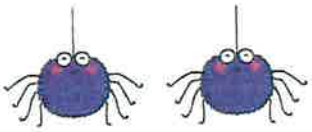 = ◯

_____

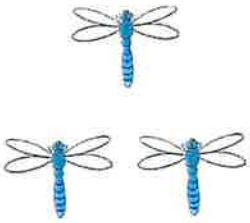 + 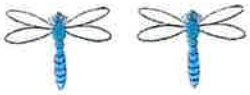 = ◯

_____

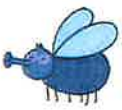 + = ◯

_____

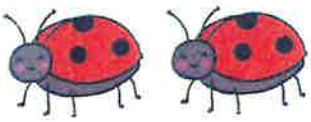 + 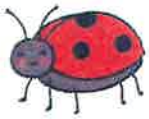 = ◯

_____

_____

CI M: SSM.

Recognising 2D Shapes

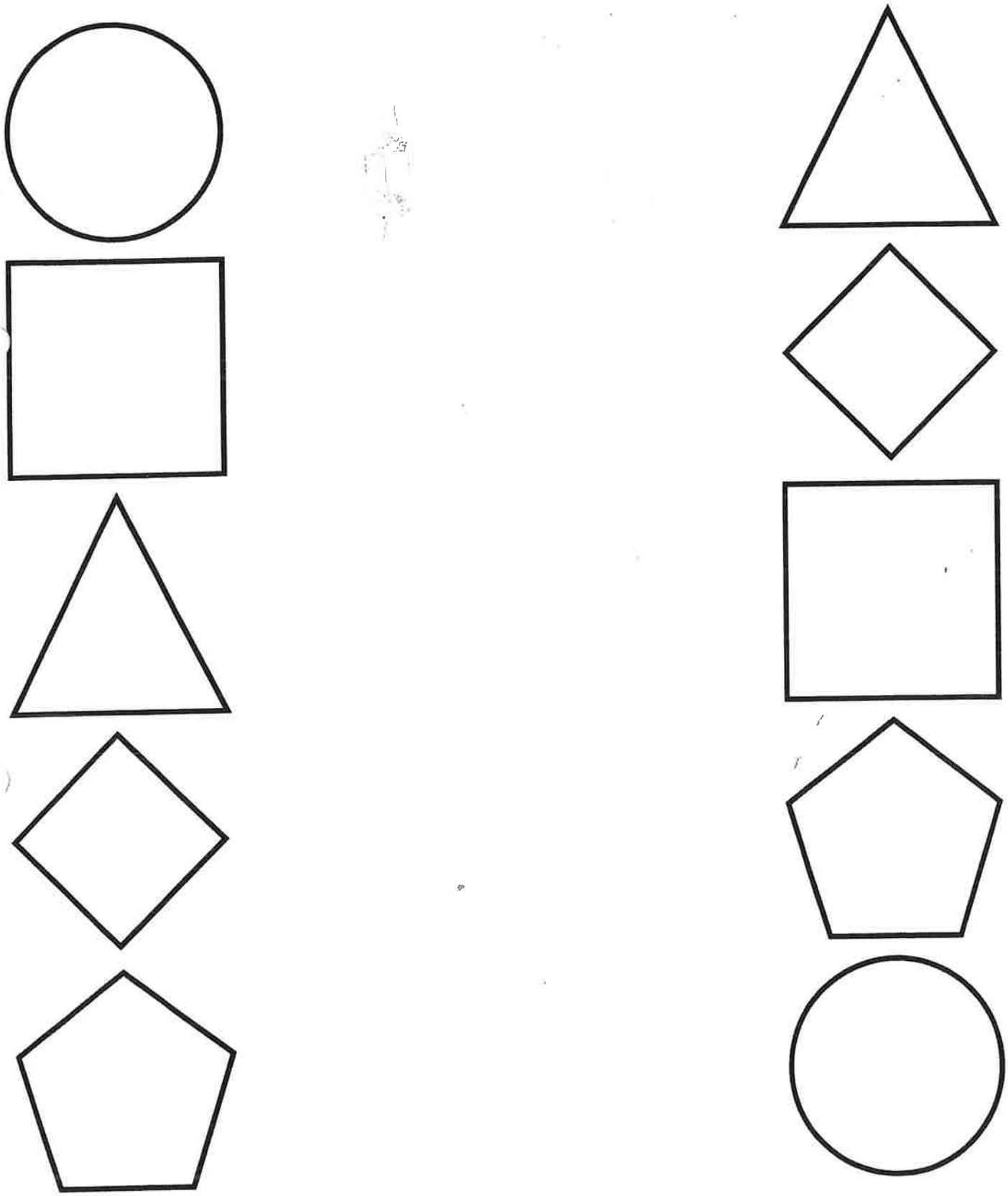

Draw a line to connect the matching shapes.