(1) 15-05-20
M:SSM:N

Maths Activity Mats

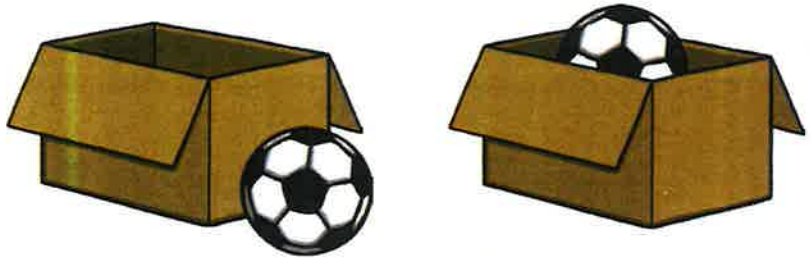

Which picture shows the ball **in the box**? Circle it.

Can you make the glass **half full**?

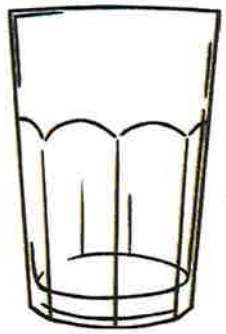

Share **4 cakes** between the **2 teddies**.

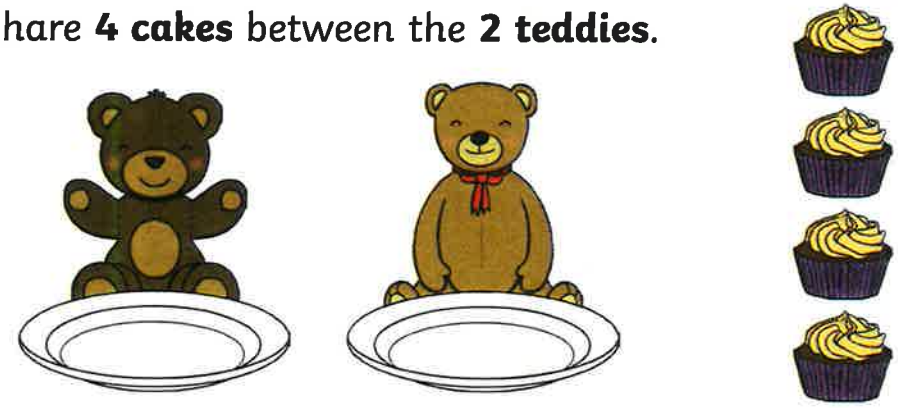

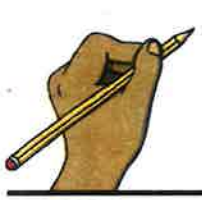

Can you work out the answer?

8 - 3 = ☐

0 1 2 3 4 5 6 7 8 9 10

1 2 3 4 5 6 7 8 9 10

Name (CI) M·N Date 15·05·20

Counting minibeasts

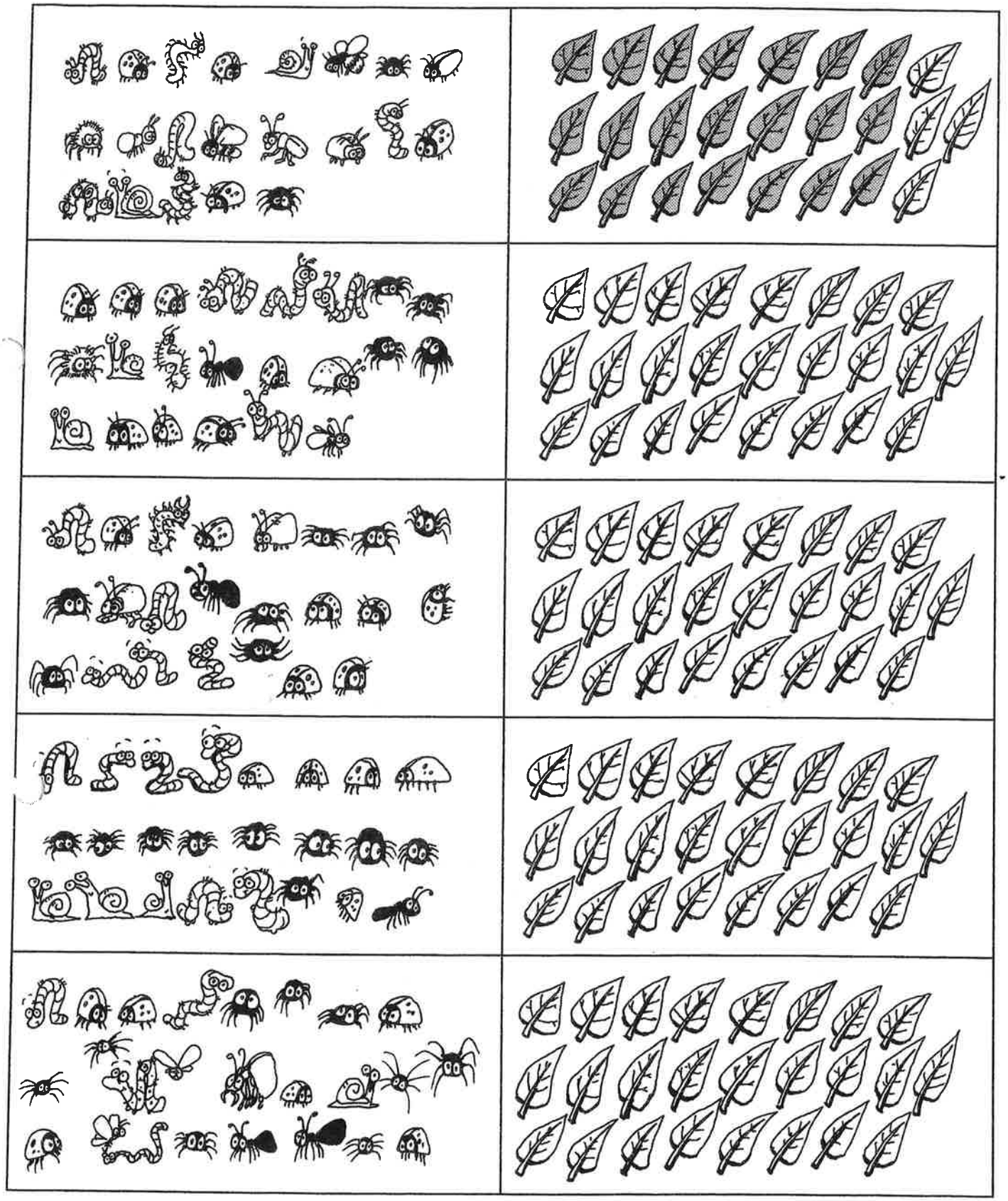

Teacher instructions

Look at each set of minibeasts in the first column. Count each set in turn and then colour the same number of leaves in the second column.

Collins Primary Maths © HarperCollins*Publishers* Ltd 2000