(1) M: N, SM
17-05-20

Maths Activity Mats

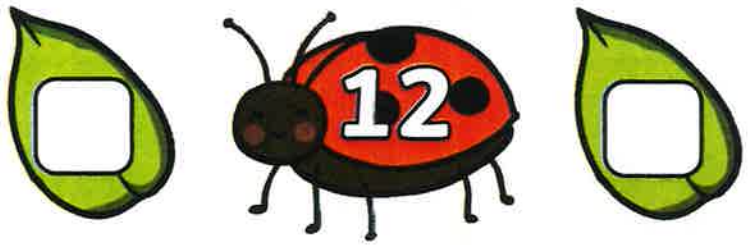

Can you write **one more** and **one less** than 12?

one less

one more

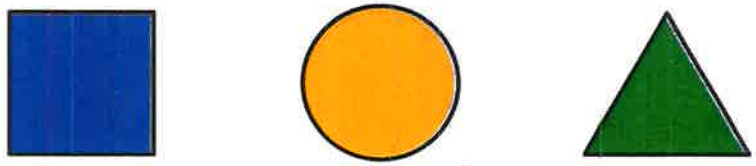

Which shape has **4 sides**? Circle it.

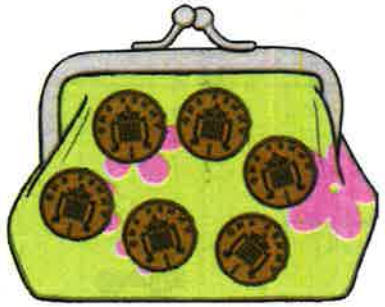

How much money is in the purse?

p

Can you work out the answer?

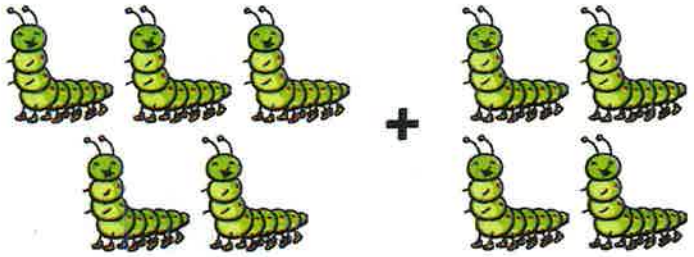

+ =

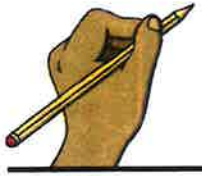

1 2 3 4 5 6 7 8 9 10

visit twinkl.com

17-05-20 (1) M.N.

Addition and Subtraction to 20 with a Number Line

Example:

11 - 5 = 6

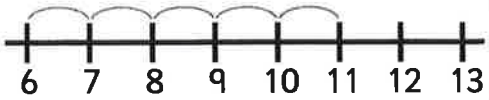

Can you work out the answer and draw a picture or write a sentence about it?
The first one is done for you.

18 - 6 =

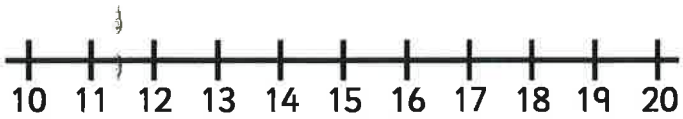

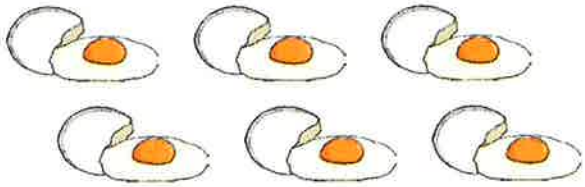

My Dad buys 18 eggs but breaks 6 of them. How many eggs does he have left?

8 + 12 =

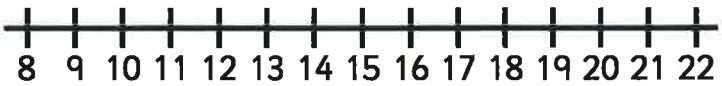

11 + 9 =

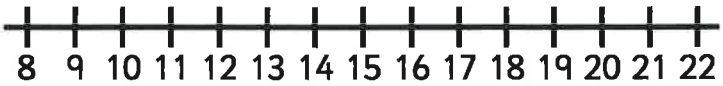

17 - 8 =

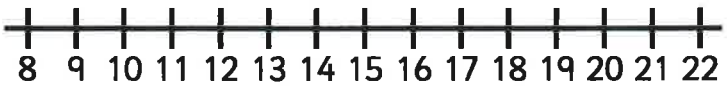