18-05-20. (1)
M: N, SSM

Maths Activity Mats

Can you draw a **triangle**?

How many corners does it have? ☐

Which number comes next?

8 9 10 ☐

Can you work out the answer?

6 + 2 = ☐

0 1 2 3 4 5 6 7 8 9 10

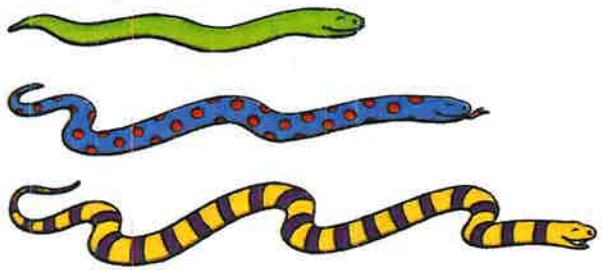

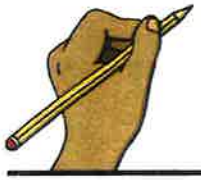

Which snake is the **longest**? Circle it.

1 2 3 4 5 6 7 8 9 10

Name 18·05·20 (I) M, SSM

Tall and short

1

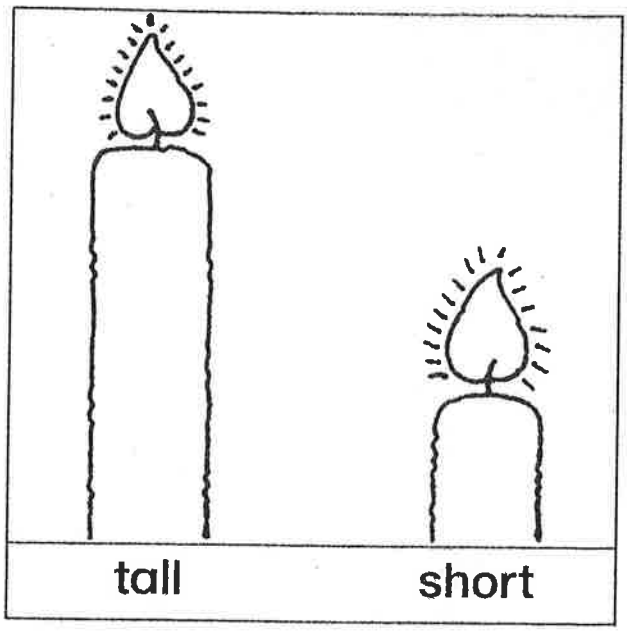

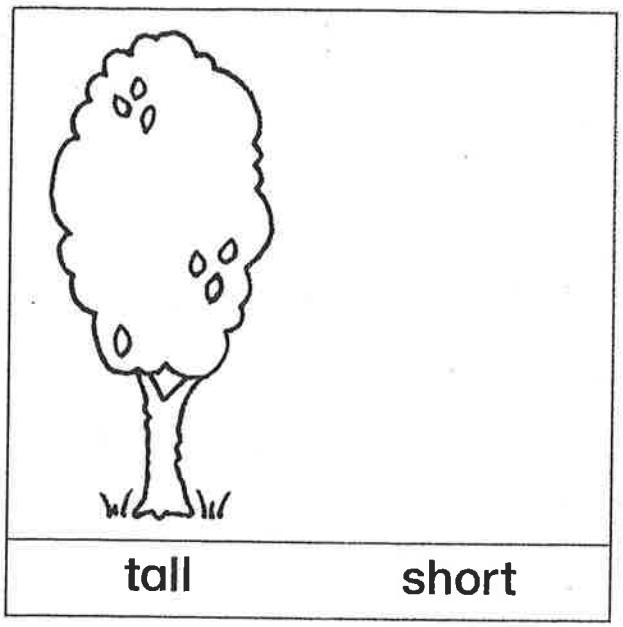

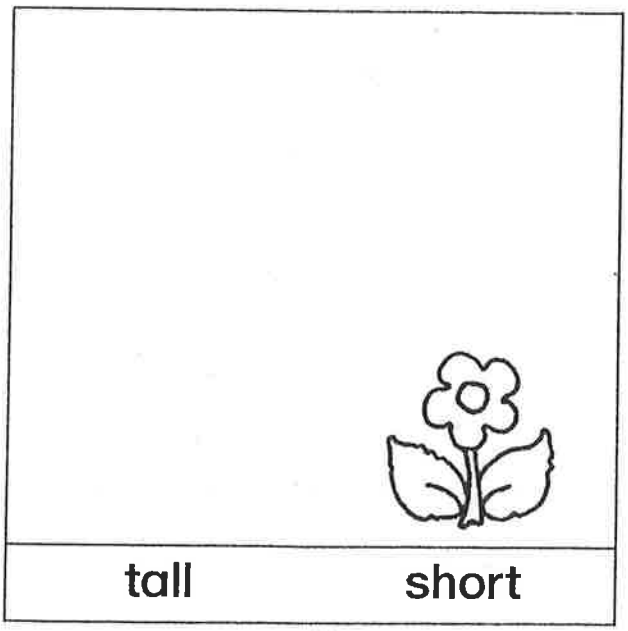

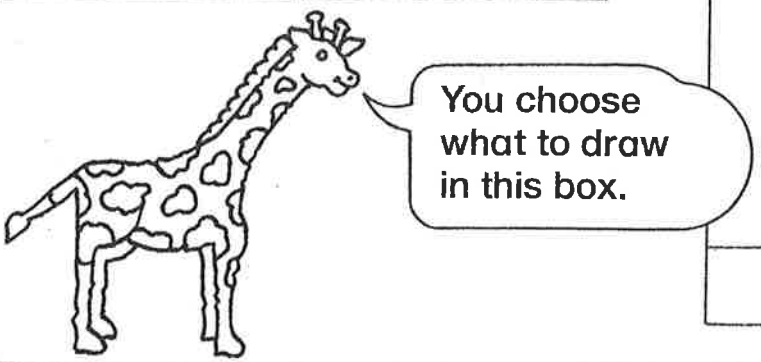

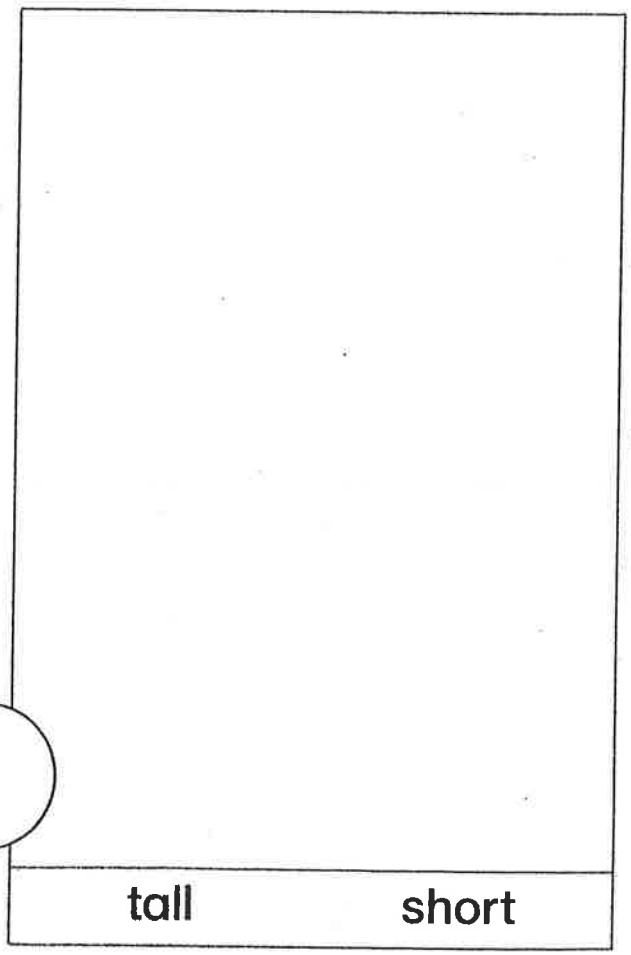

Draw and colour.

Date

1:17 Length (2)
Comparing and ordering objects without measuring; using 'tall' and 'short'.

© 1992 Collins Educational (an imprint of HarperCollins*Publishers*) STEPS 1