Addition and Subtraction

Learning Objective:
To add and subtract numbers to 20

MS: Place Value.

More than or less than

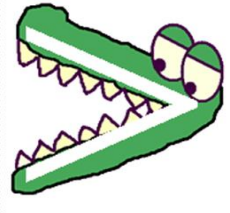

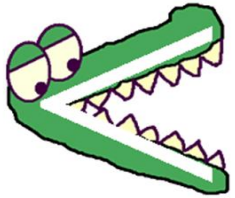

Remember the crocodile always wants to eat the greater or larger number!

MS: Place Value.

More than or less than

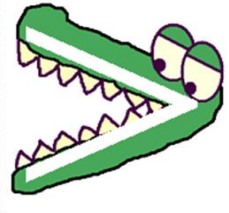

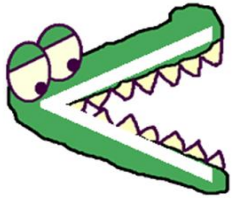

9 ____ 12

MS: Place Value.

More than or less than

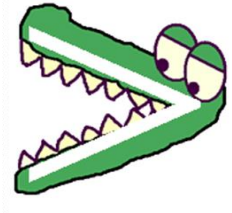

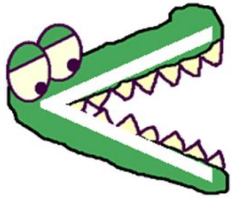

14 ___ 6

MS: Place Value.

More than or less than

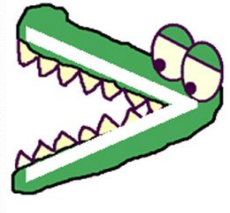

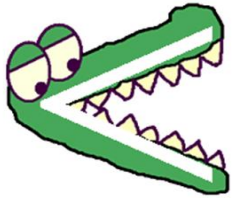

70 ___ 100

MS: Place Value.

More than or less than

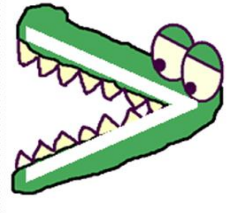

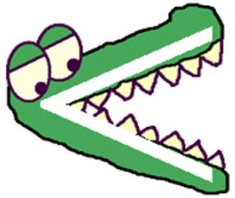

0 ___ 83

MS: Place Value.

More than or less than

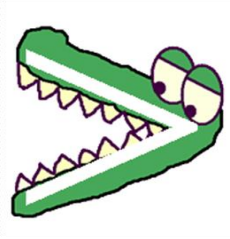

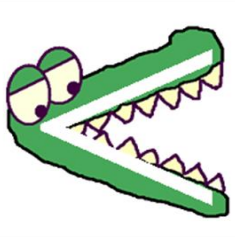

41 ___ 85

Learning Objective:
To add and subtract
numbers to 20

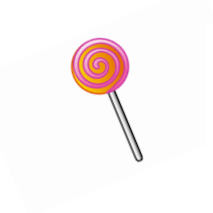
3p

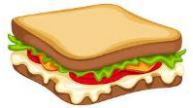
7p

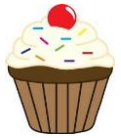
4p

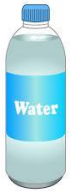

1p

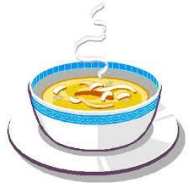
10p

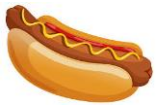
3p

Some children go to a café for lunch.

This is the menu they can choose from.

Each child has 20p to spend.

Work out how much each child spends and then how much change they will get.

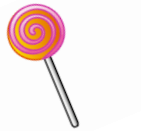
3p

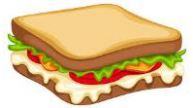
7p

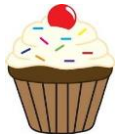
4p

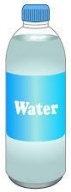

1p

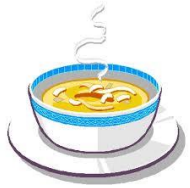
10p

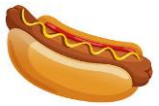
3p

Ben buys 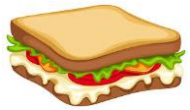 and 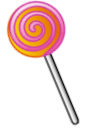 . He spends...

His change is...

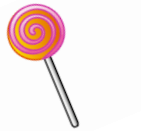
3p

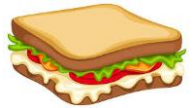
7p

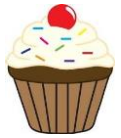
4p

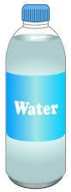

1p

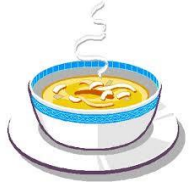
10p

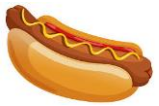
3p

Isla buys 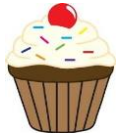 and 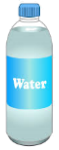

. She spends...

Her change is...

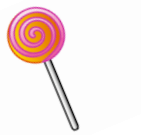
3p

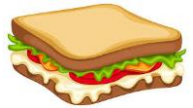
7p

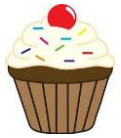
4p

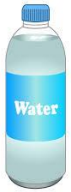

1p

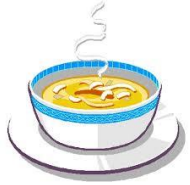
10p

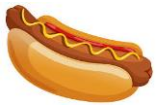
3p

Frank buys 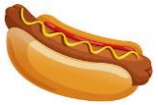 and 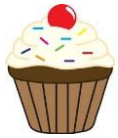 . He spends...

His change is...

Task: Use your knowledge of addition and subtraction to complete the 'addition and subtraction' activity.

Remember: Use a number line for support and always check your calculations by using the inverse!