LEVEL 1

Telling the Time on an Analogue Clock

o'clock, half past and quarter to/past

Draw the hands on the clock face.

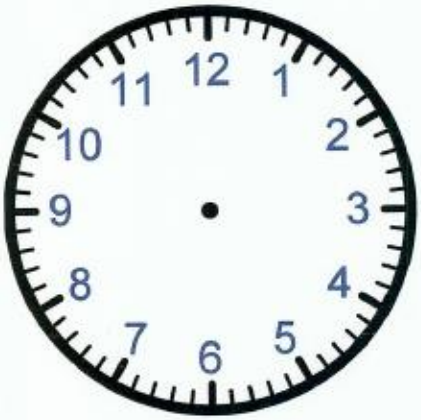

Seven o'clock

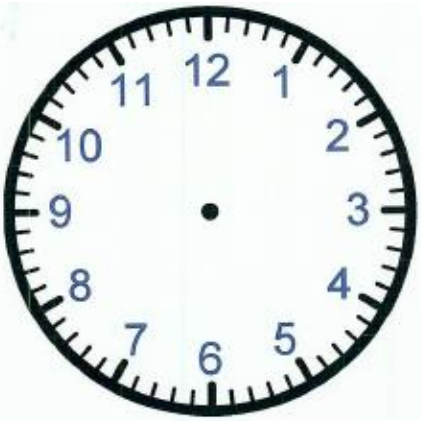

Quarter past Nine

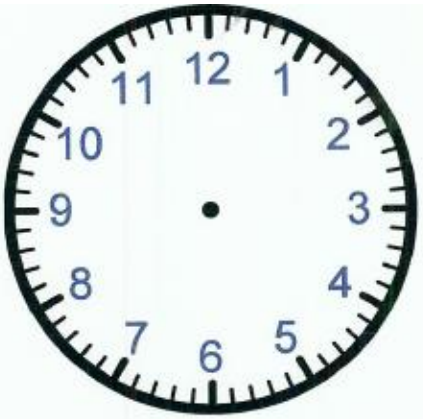

Half past Three

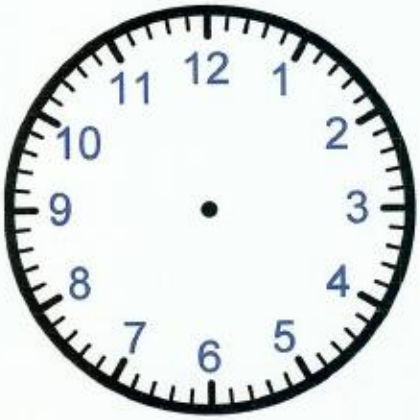

Twelve o'clock

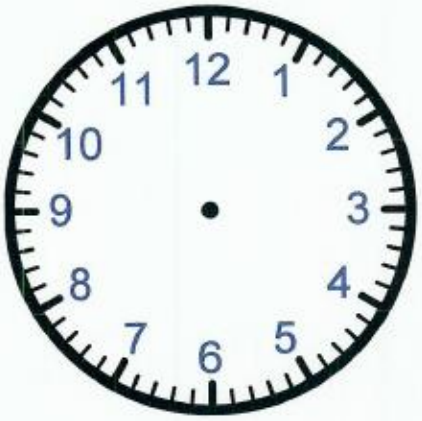

Quarter to Seven

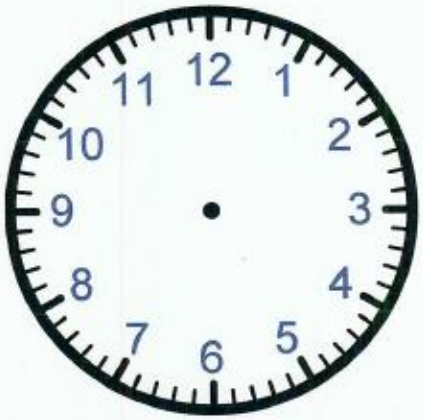

Quarter to Three

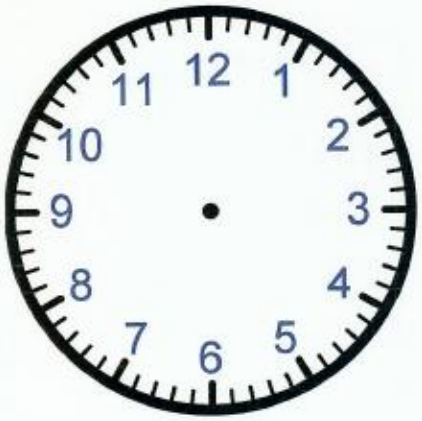

Quarter to Eight

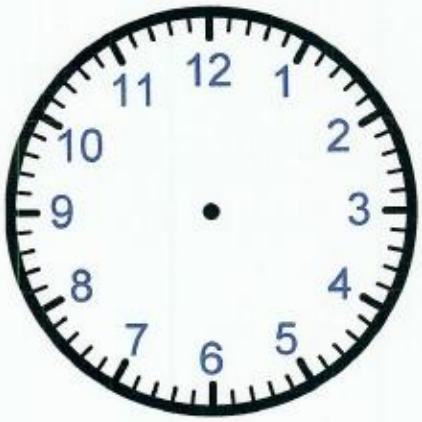

Quarter to Eleven

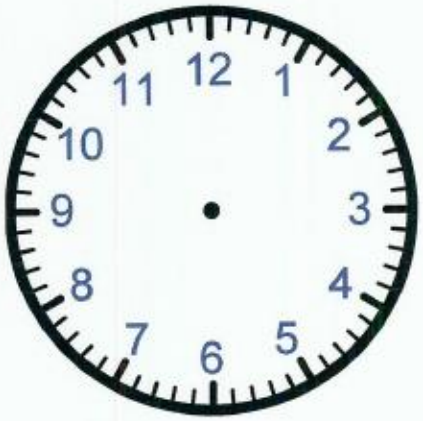

Quarter past Eight

LEVEL 1

Telling the Time on an Analogue Clock

o'clock, half past and quarter to/past

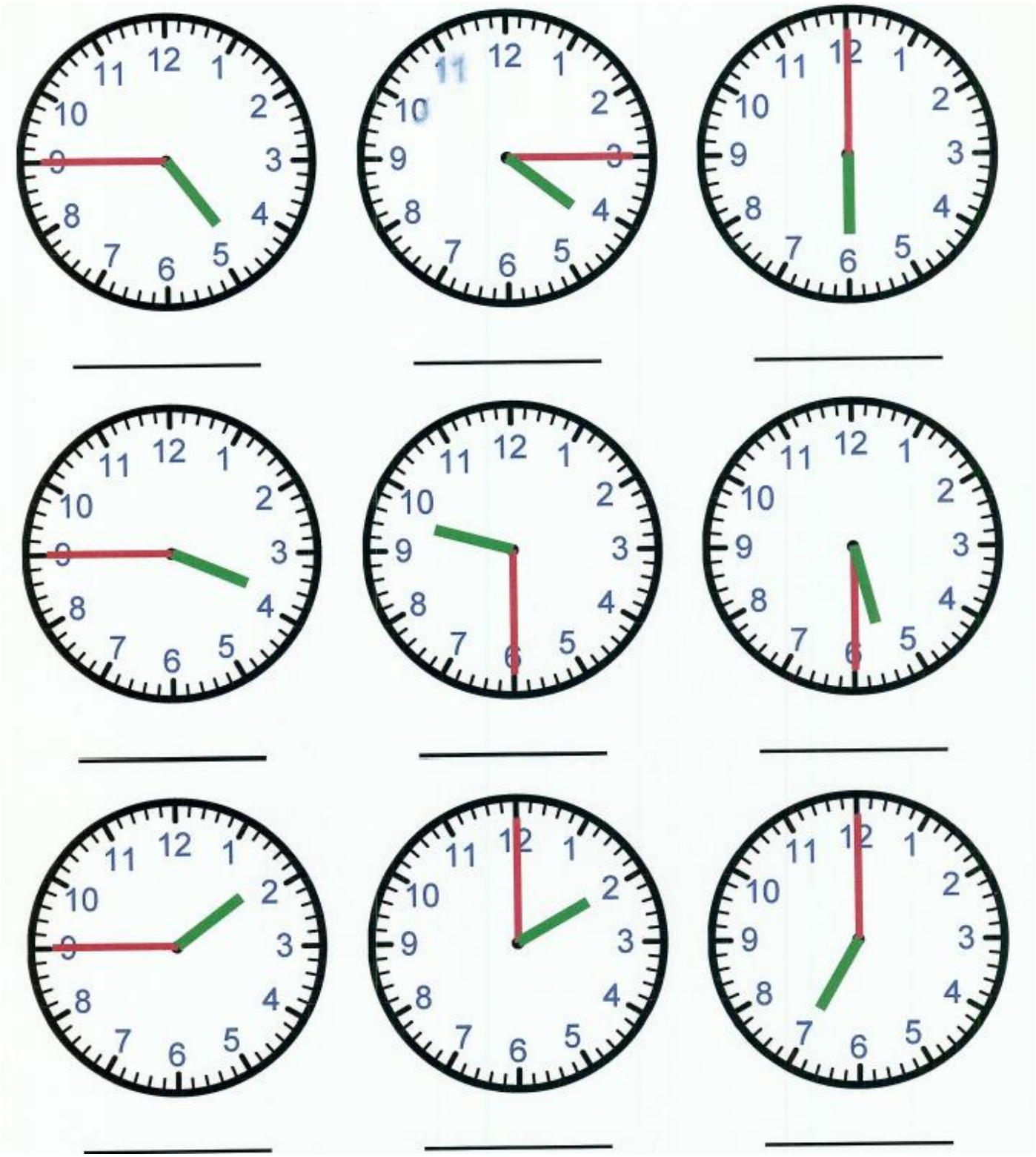

Write the time shown on the clock in words.

LEVEL 2

Telling the Time on an Analogue Clock

to the nearest 5 minutes

Draw the hands on the clock face.

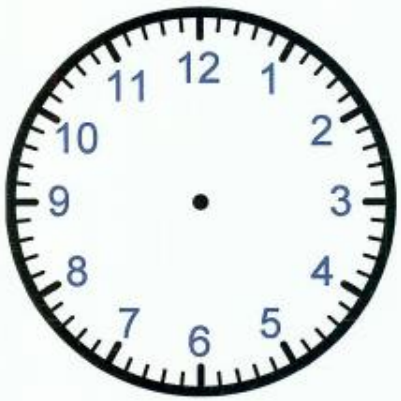

Five to Twelve

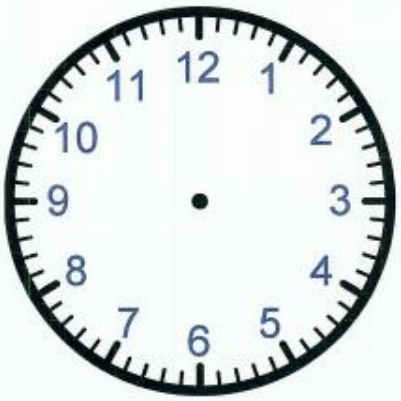

Twenty-five past Eight

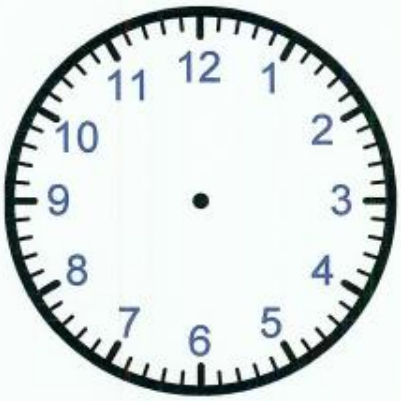

One o'clock

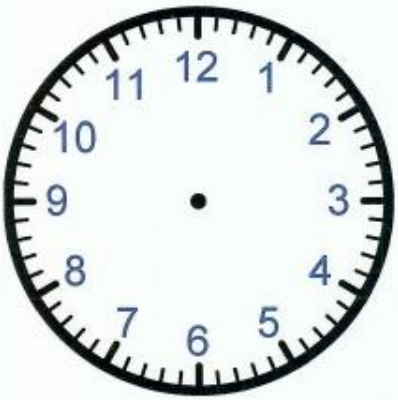

Quarter past Eight

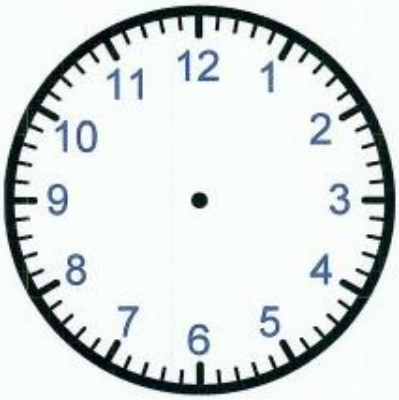

Twenty-five to Four

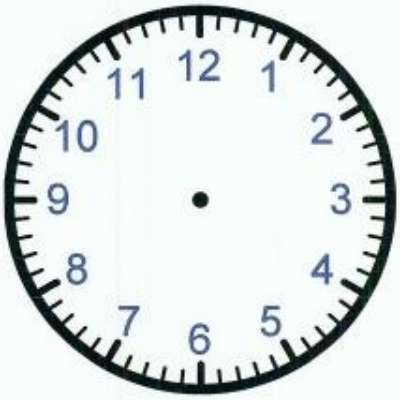

Five past Eleven

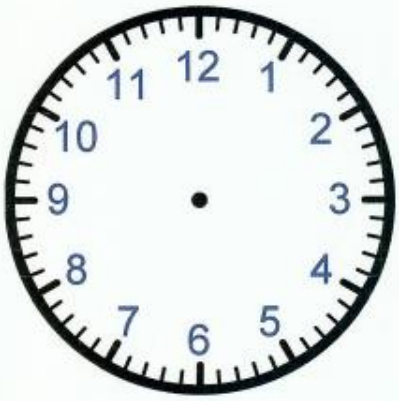

Ten past Eleven

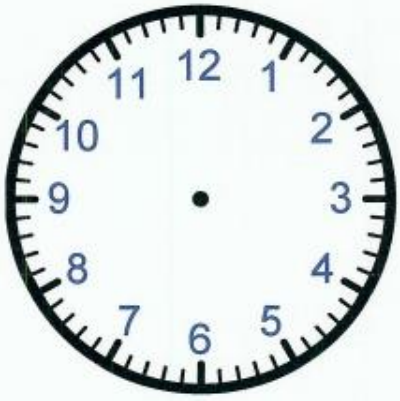

Quarter past Seven

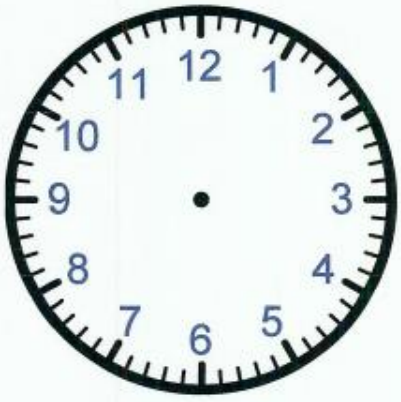

Twenty to Three

LEVEL 2

Telling the Time on an Analogue Clock

to the nearest 5 minutes

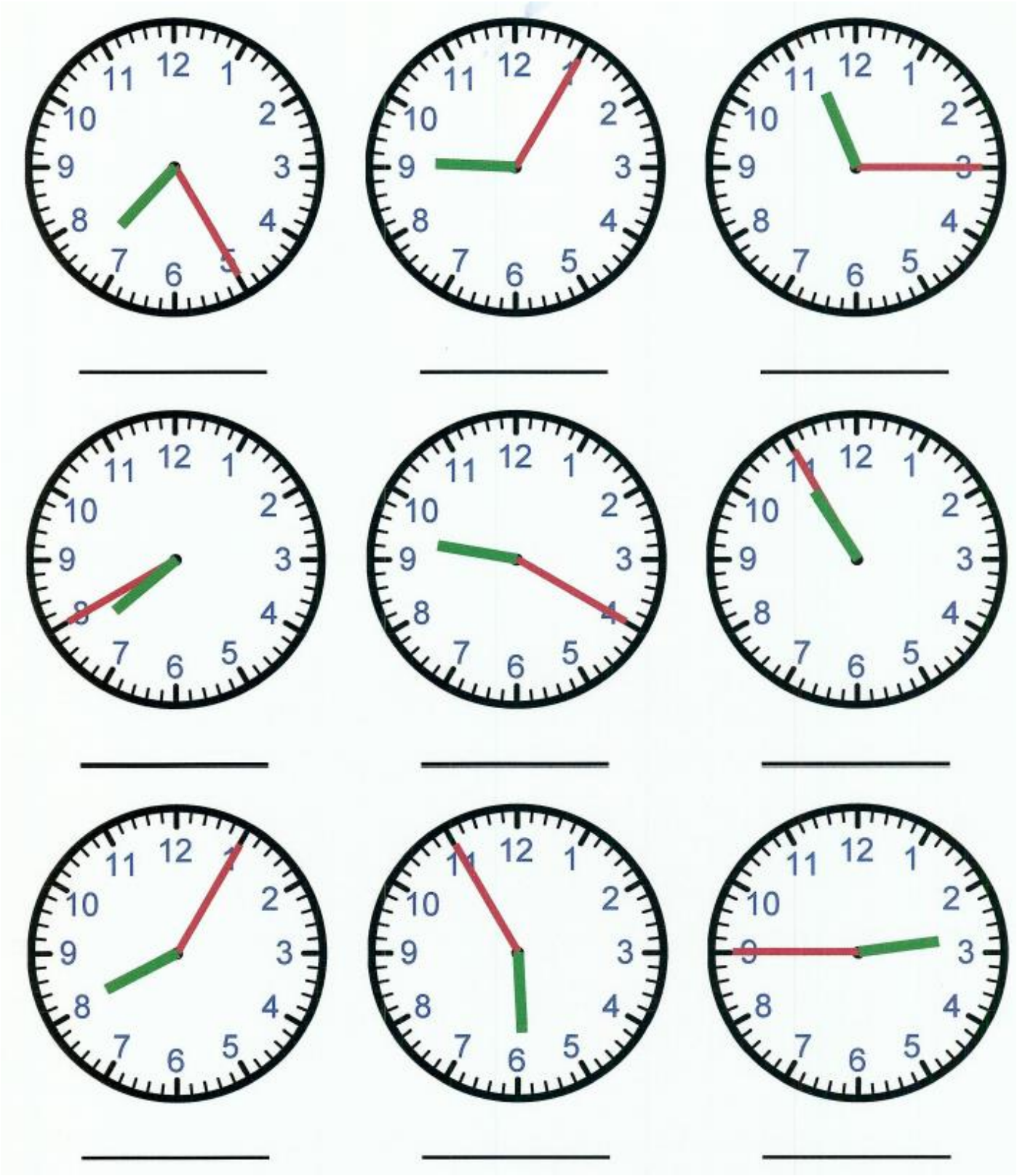

Write the time shown on the clock in words

LEVEL 3

Telling the Time on an Analogue Clock

to the nearest minute

Draw the hands on the clock face.

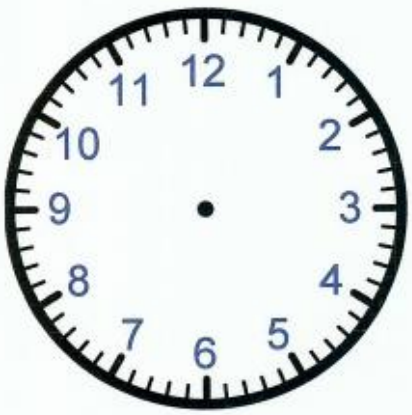

Sixteen past Nine

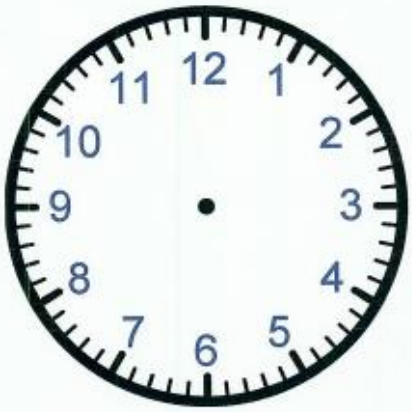

Twenty-nine to Eleven

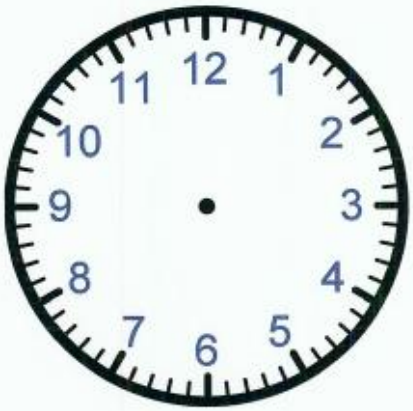

Thirteen to Seven

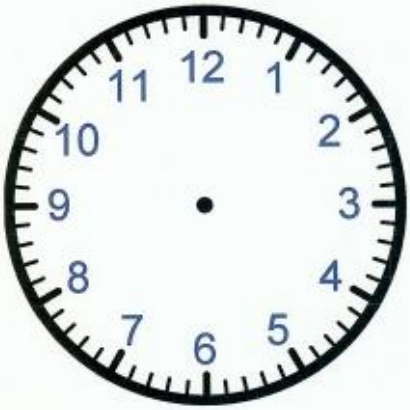

Twenty-three past Eleven

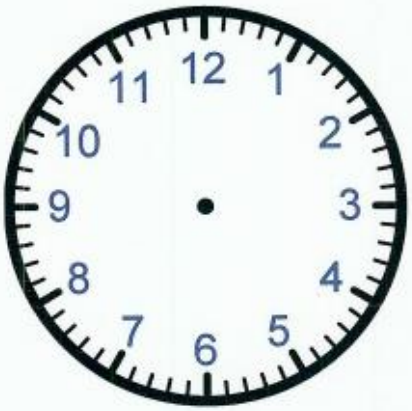

Twenty-four past Ten

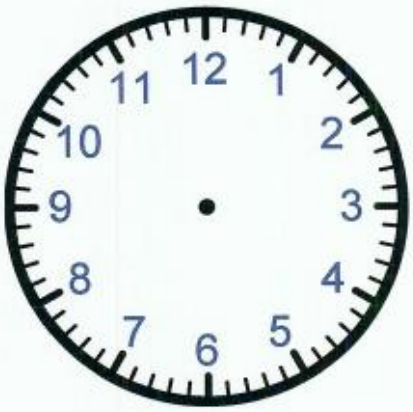

Six past Eleven

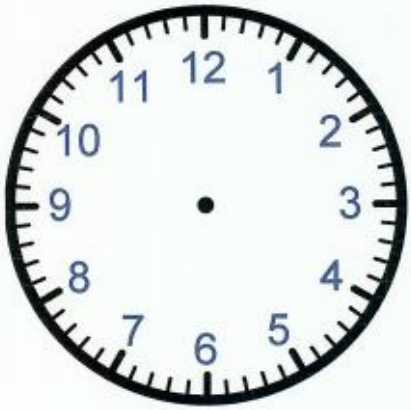

Fourteen past Seven

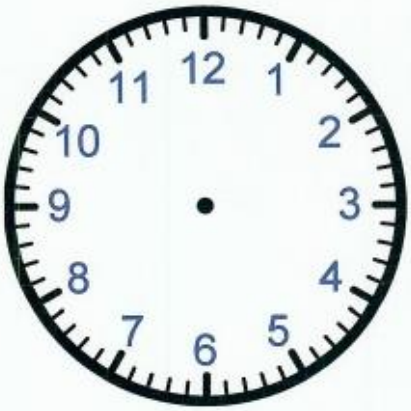

Eleven to Two

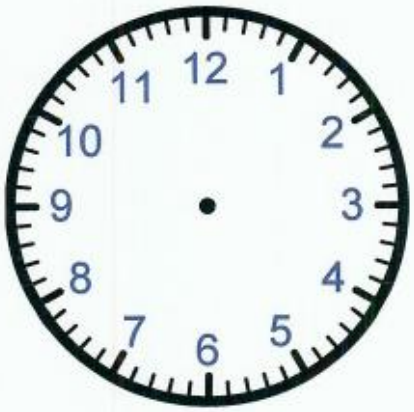

Seventeen past Nine

LEVEL 3

Telling the Time on an Analogue Clock

to the nearest minute

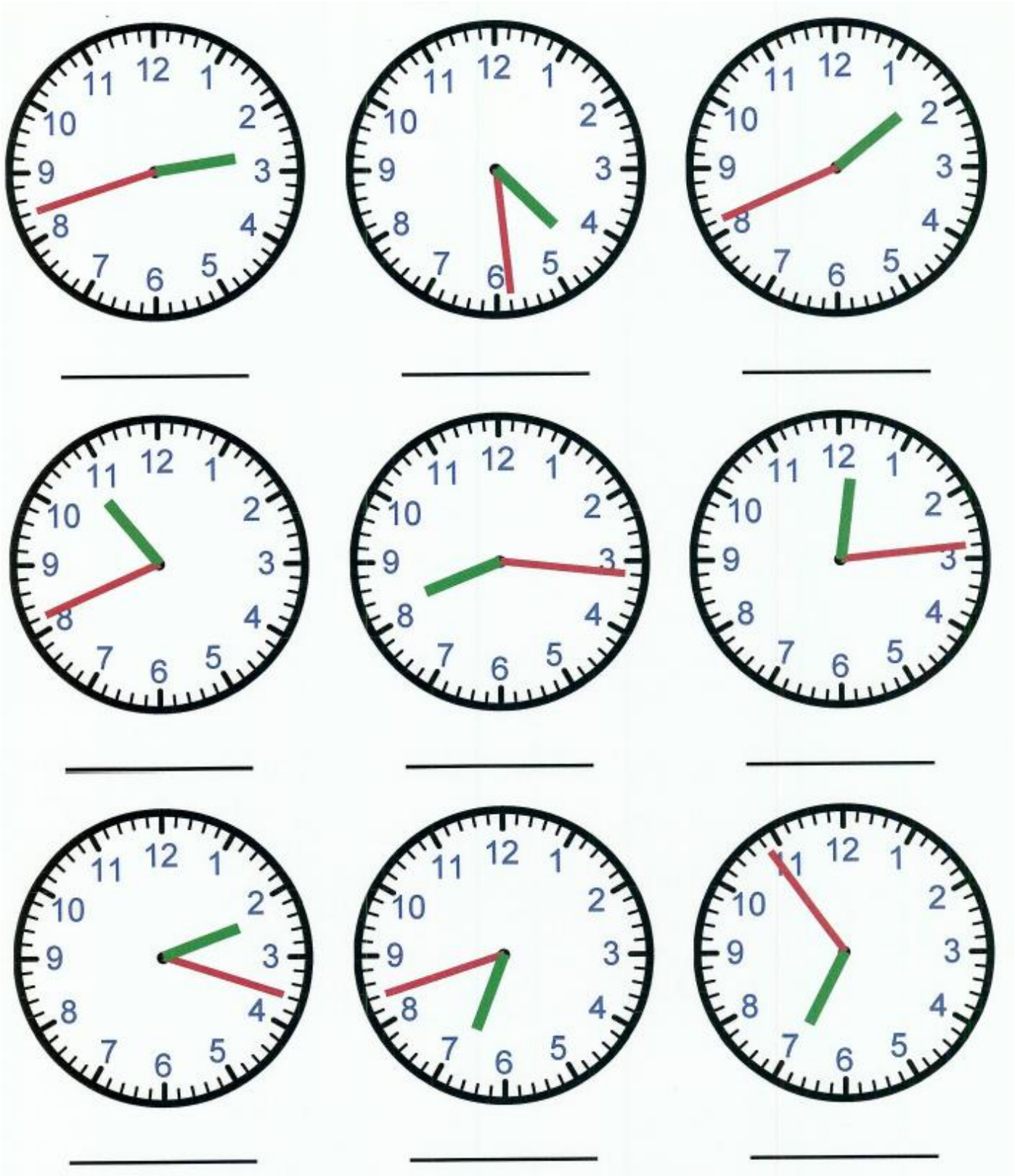

Write the time shown on the clock in words