Digital to Analogue

Draw the hands on the clock to show the time.

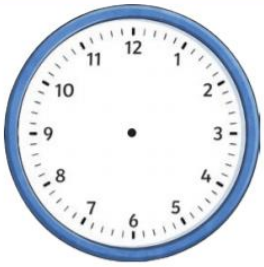 04:20	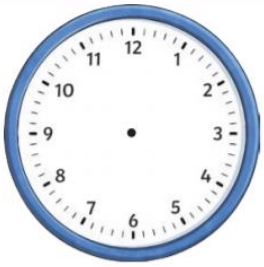 02:15	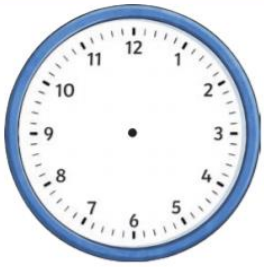 05:25	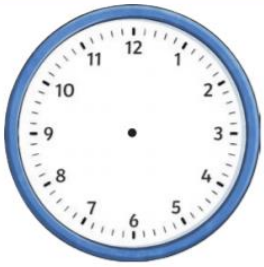 07:25
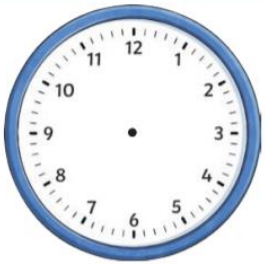 06:30	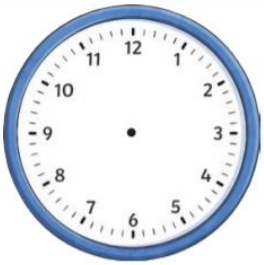 09:25	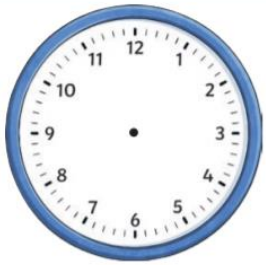 12:15	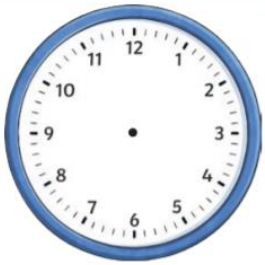 03:30
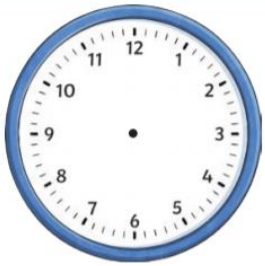 12:10	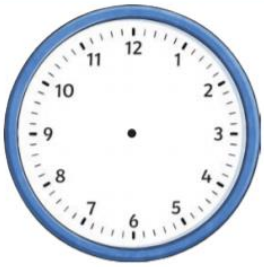 08:05	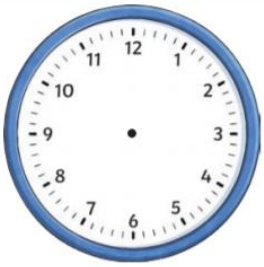 03:00	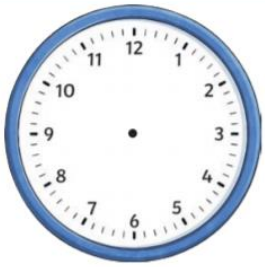 06:45
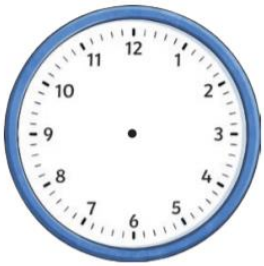 03:40	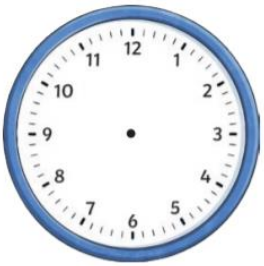 11:55	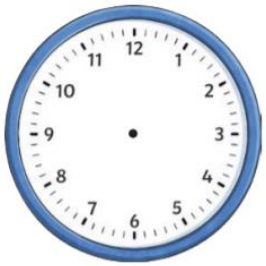 07:05	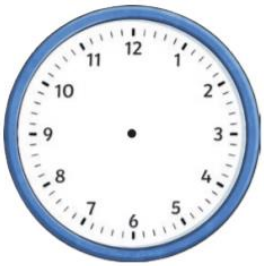 02:20
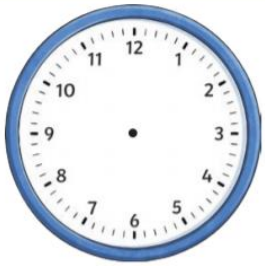 11:00	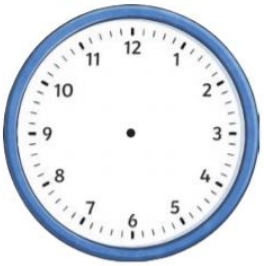 06:35	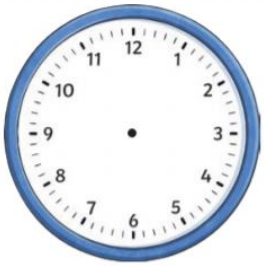 09:10	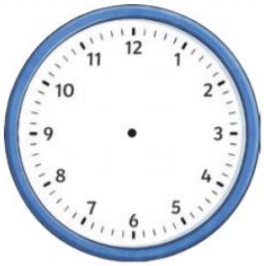 12:00

Analogue to Digital

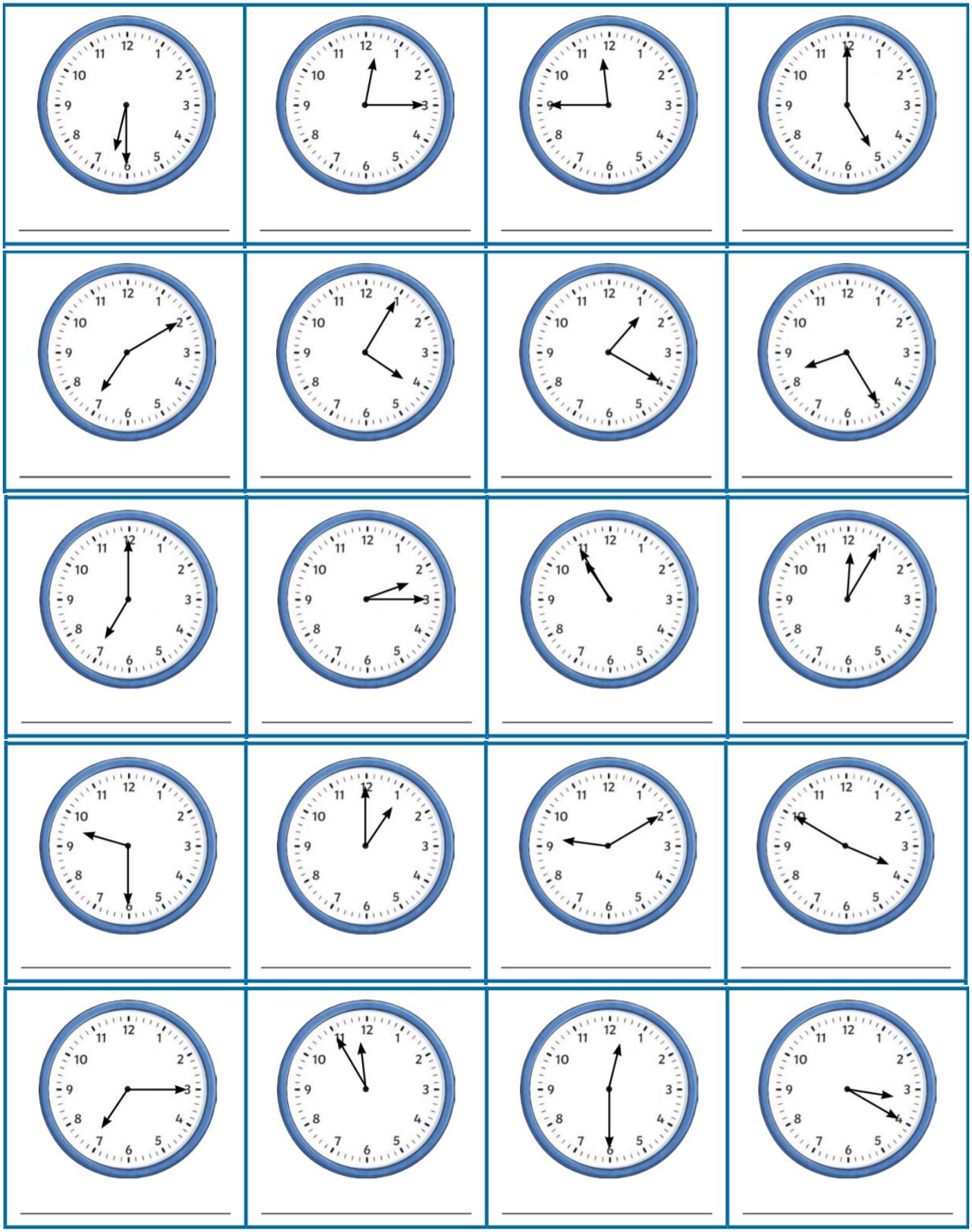

Write the digital time shown under the clock. Remember to write your answer with four digits:

_ _ : _ _