Name: Date: AS

Symmetrical patterns

- Complete each pattern of shaded squares so that it is symmetrical about the line.

1.

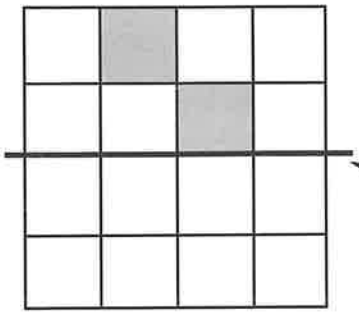

2.

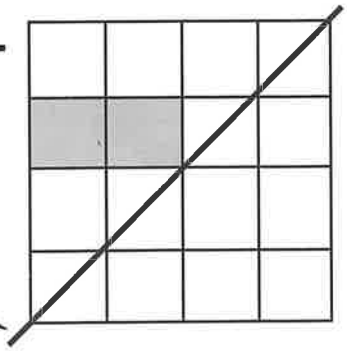

lines of symmetry

This pattern has two lines of symmetry.

Shade in three squares that will result in a symmetrical pattern where all the squares will become shaded.

3.

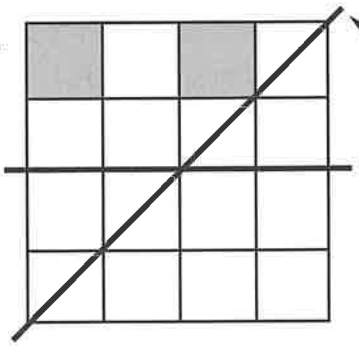

4.

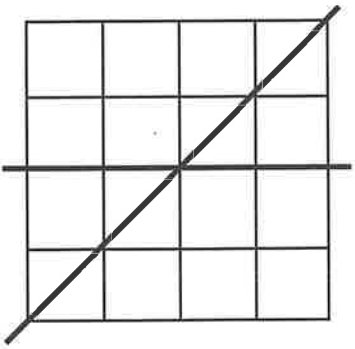

lines of symmetry

This pattern is more difficult to complete.

5.

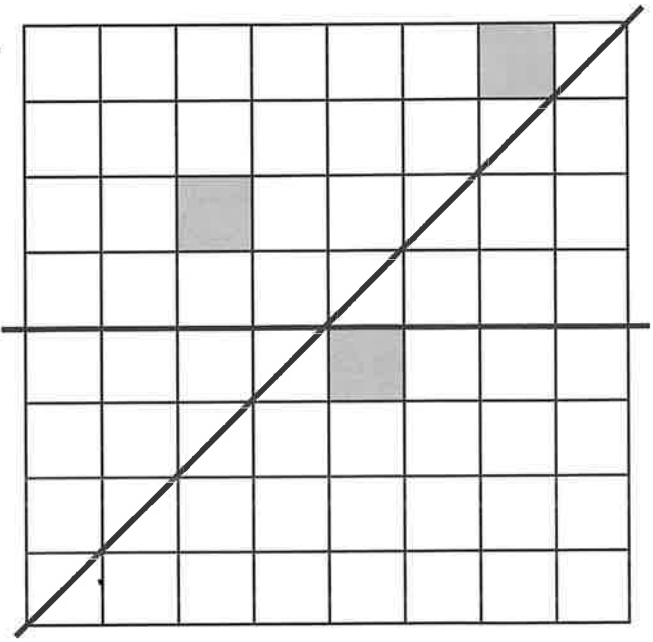